Monday, June 21, 2021

What are six figure grid references?

Lesson objectives;
To develop a greater understanding of how to read maps using grid references.
To develop a greater understanding of how to be more accurate with locating places.

To be able to apply six figure grid references to find places on an OS map (level 5)

To be able to indentify how to work out six figure grid references (level 4)

To be able to recall how to work out 6 figure grid references and why they are important. (level 3)

Starter

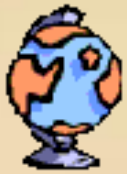

Copy the shapes into your books and write down their four figure grid reference.

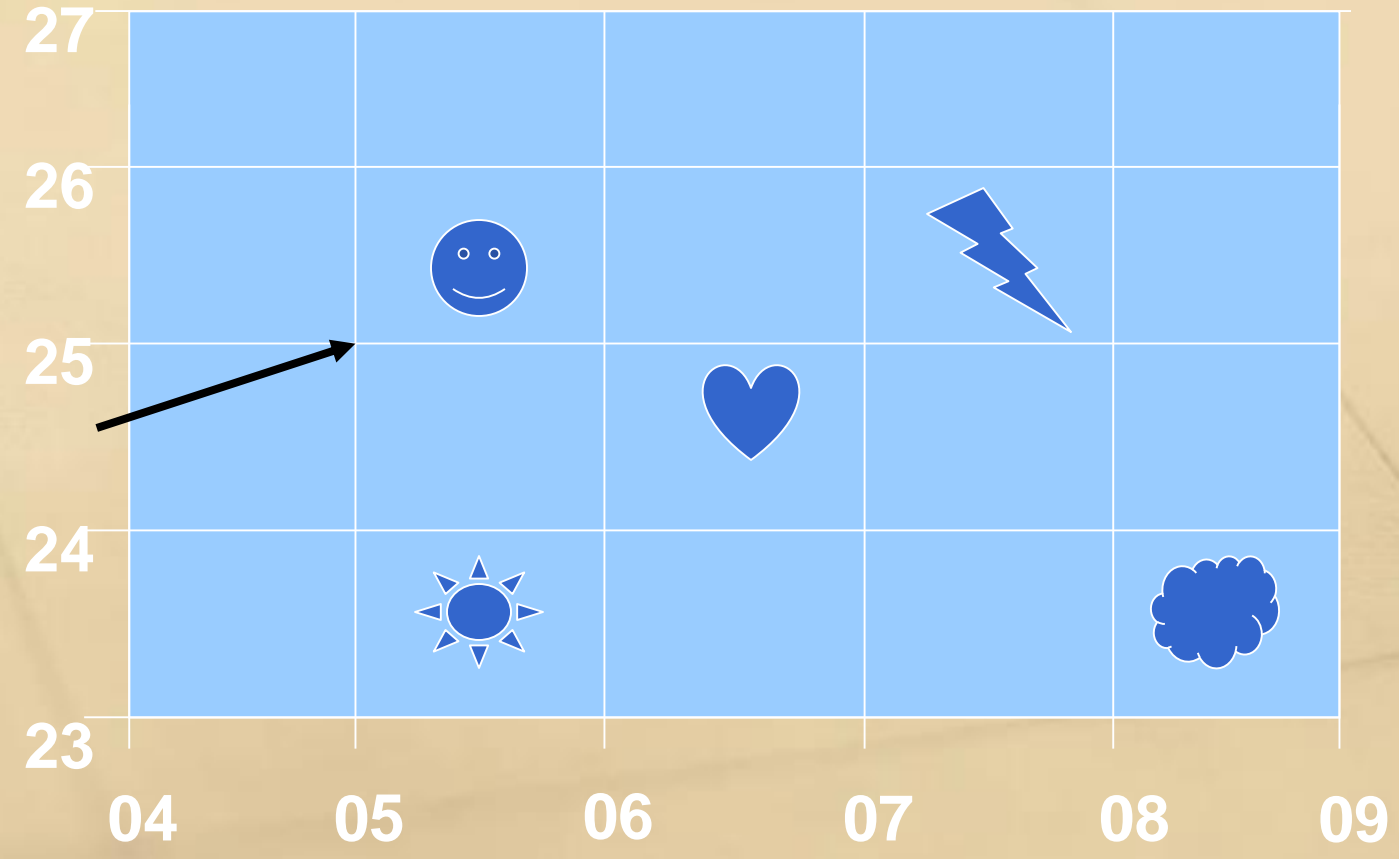

Always read a grid reference from the bottom left corner of the grid.

This would be ___ ___ ___ ____

Starter

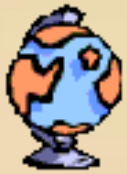

Copy the shapes into your books and write down their four figure grid reference.

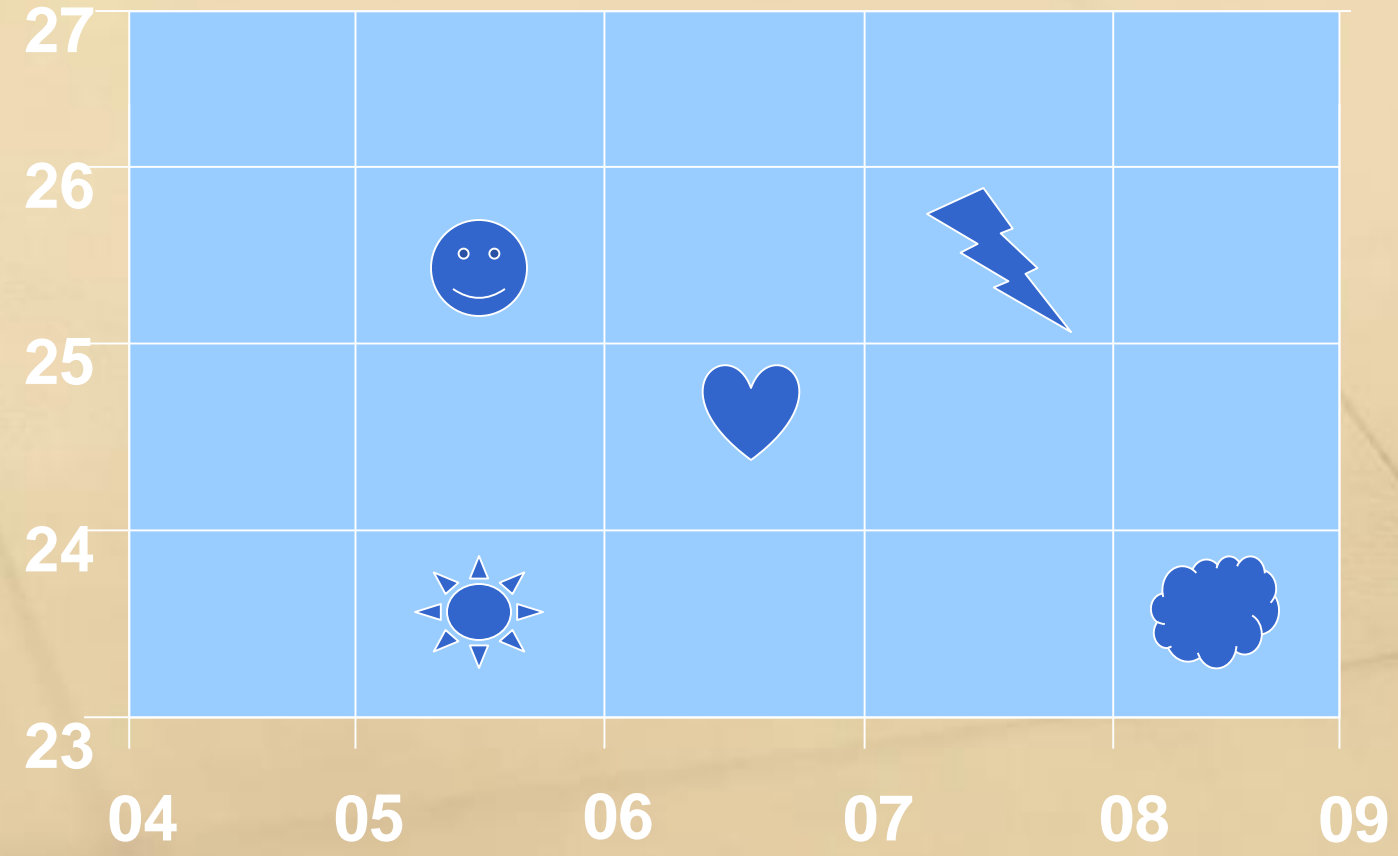

The golden rule

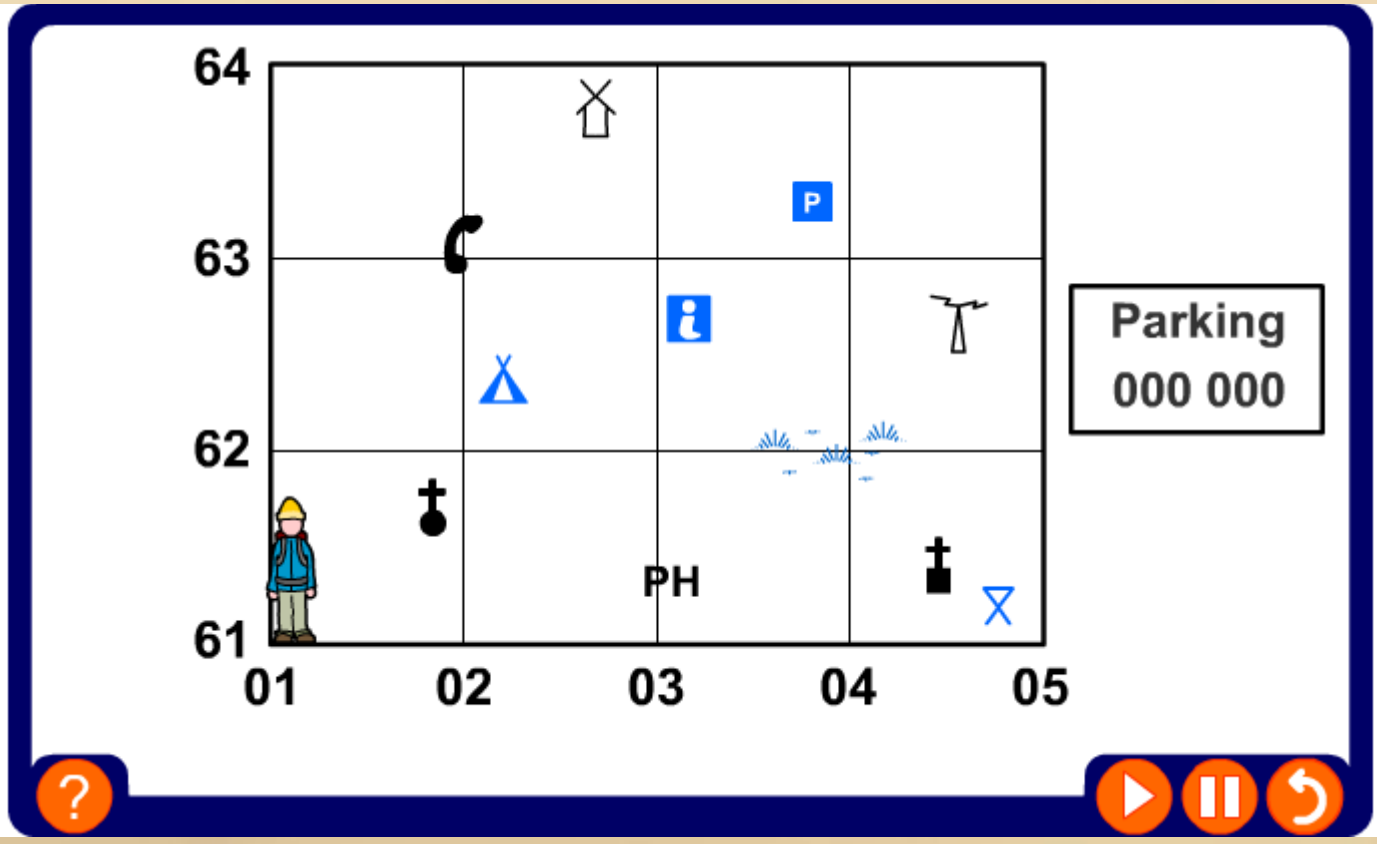

'Along the corridor and then up the stairs'

Working out 6 figure grid references

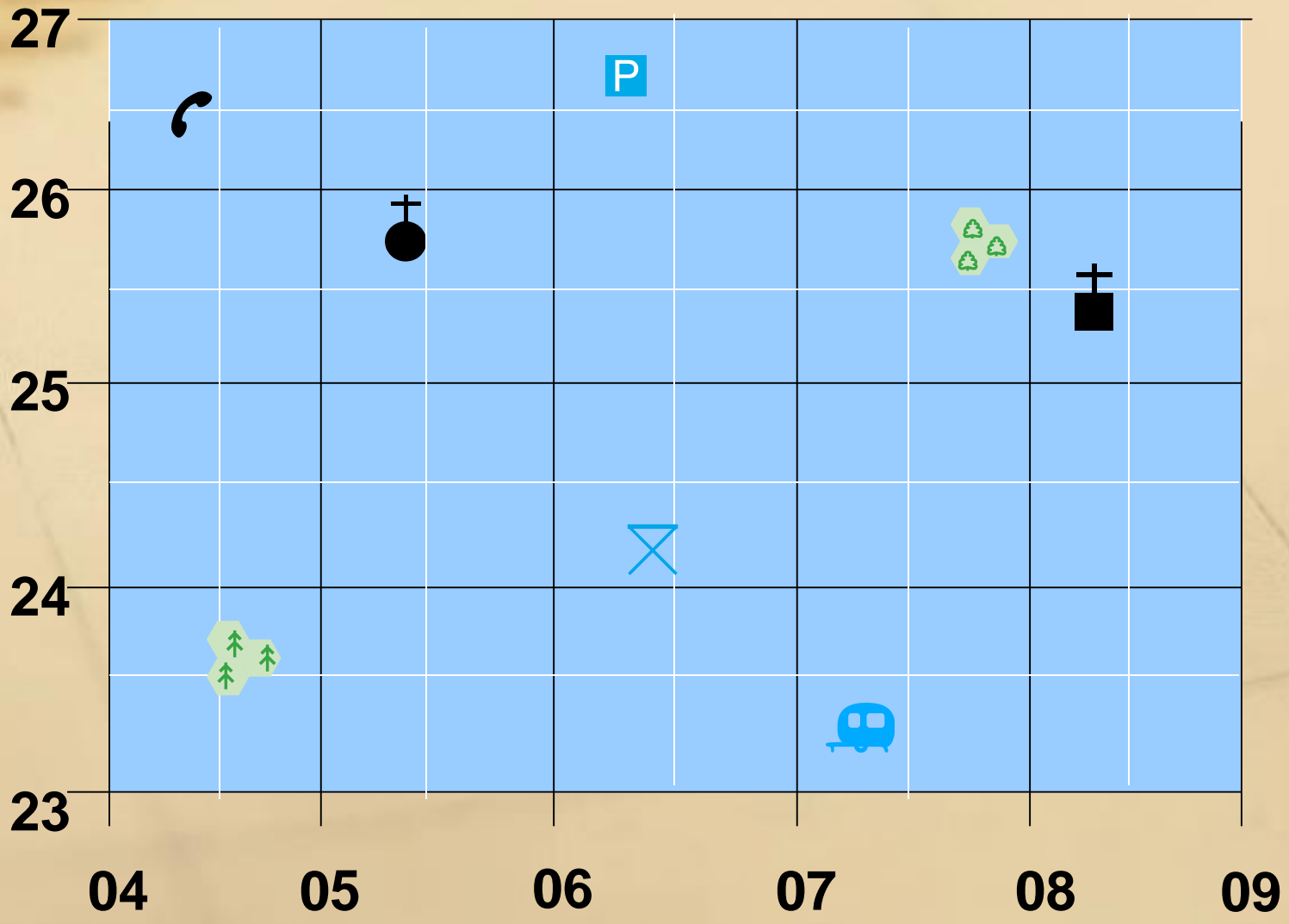

Why do we use 6 figure grid references?

To be able to recall how to work out 6 figure grid references and why they are important. (level 3)

Task;
Complete the following sentence

1) We use a 6 figure grid reference because

.....

2) 6 figure grid references are better than 4 figure grid references because.

.....

3) We work out 6 figure grid references by.....

Practice…..

To be able to indentify how to work out six figure grid references (level 4)

6 figure grid references

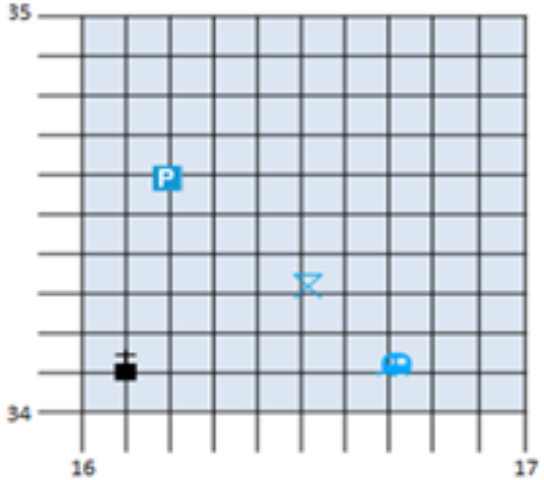

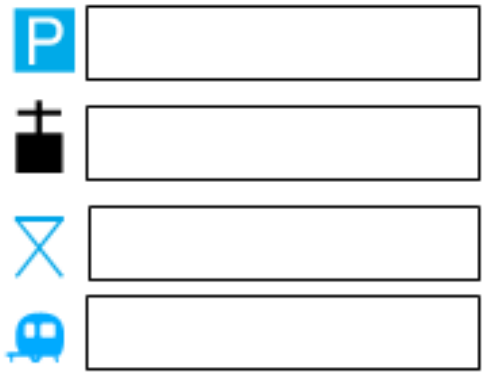

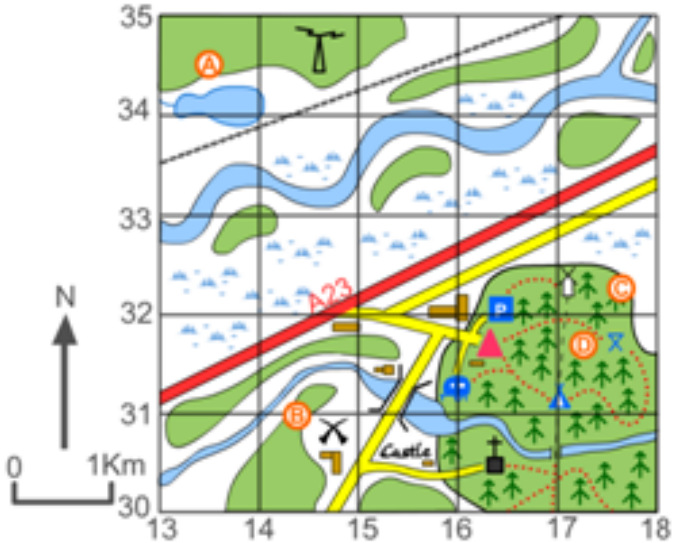

Give the 6 figure grid reference for each of the symbols below.

Give the 6 figure grid references for:

A) _____

B) _____

C) _____

D) _____

Give the 6 figure grid reference for:

The triangle_____

The castle_____

The church ( ) _____

Which is the correct grid reference……

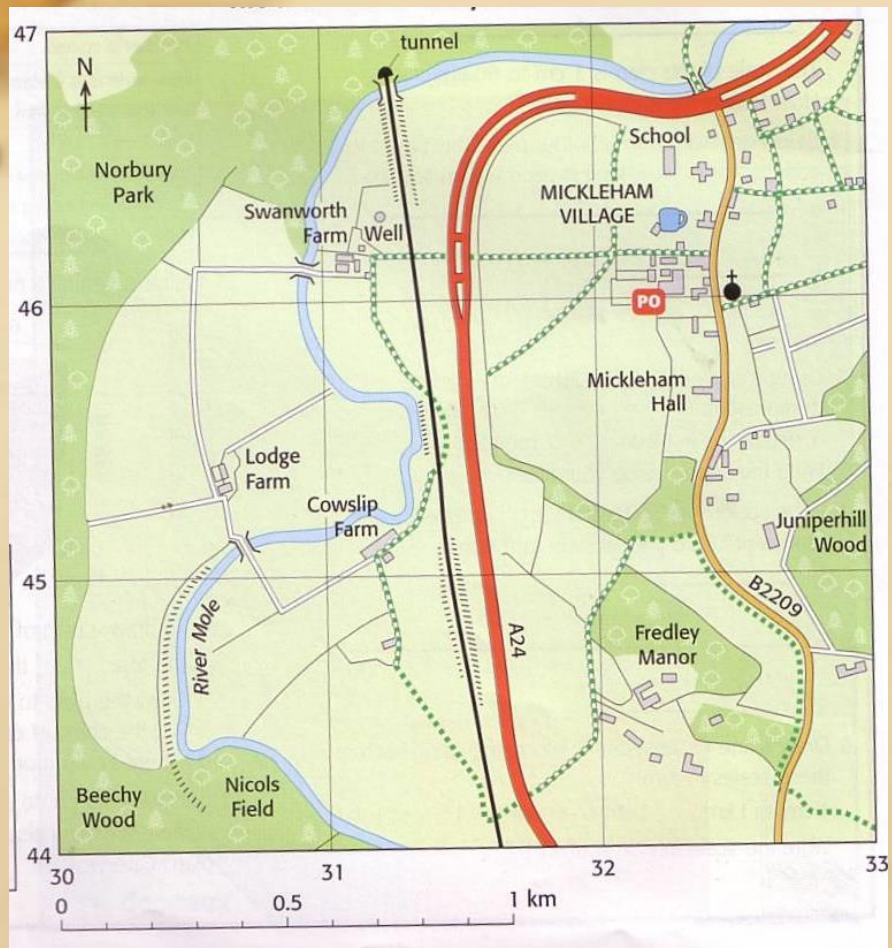

1. The tunnel.

a) 313468 b) 315468

2. The school

a) 323465 b)323468

3. The lodge farm

a) 307454 b) 301457

4. Fredley manor

a) 325449 b)323447

5. Cowslip farm

a) 315459 b)312451