L.O. Use the compact method to multiply 2-digit by 2-digit numbers

1. Fill in the missing numbers:

a)

			4	3	
	×		1	3	
		1_1	2	9	
		4	3	0	

(43 × 3)

(43 × 10)

b)

			2	1	
	×		1	6	
		1_1	2	6	
		2	1	0	

(☐ × ☐)

(☐ × ☐)

c)

	×				
		1	0	5	
		4	2	0	

(21 × 5)

(21 × 20)

2. Mo is calculating 34 × 23

Here is his working.

What mistake has Mo made?

What is the correct answer?

		3	4
×		2	3
	1_1	0_1	2
		6	8
	1	7_1	0

3. Work out these multiplications in your book:

a.) 52 x 34 = b.) 22 x 56 = c.) 46 x 64 = d.) 47 x 63

4. A machine prints 92 labels every minute.

How many labels will it print in three-quarters of an hour?