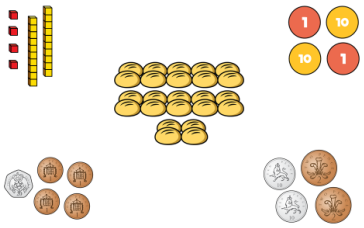

Which of these represent 24

Nov 29-11:23

Yesterday, we were looking at recognising different coins and starting to count in pence.

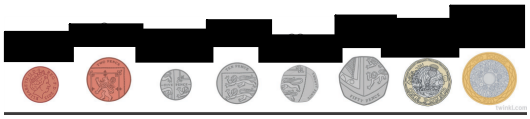

Jan 28-19:48

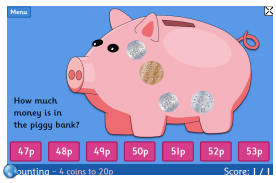

Jan 28-19:47

What else can we use to pay other than coins?

Jan 28-19:52

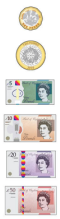

Match the coin or note to its value.

£5
£1
£50
£20
£10
£2

Jan 28-19:55

How much money is there?

a) 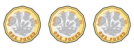

b) 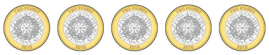

c) 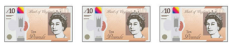

d) 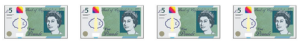

e) 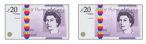

Jan 28-19:55

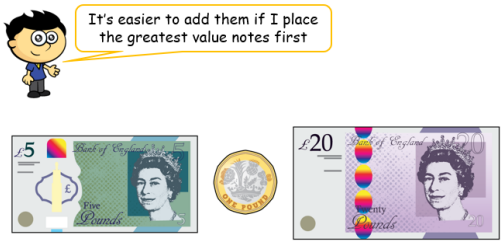

Nov 29-11:23

How much money is there?

a)

b)

c)

Jan 28-19:56

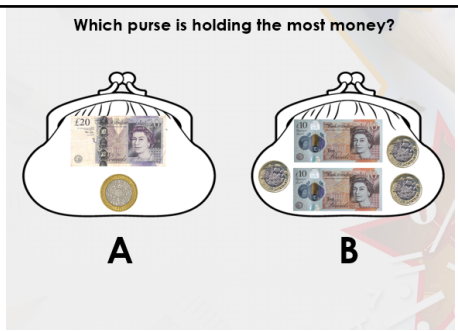

Jan 28-19:56

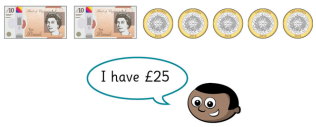

Mo has this money.

Do you agree with Mo?
Talk about it with a partner.

Jan 28-19:58

Jan 28-19:59